Name _____

Will It Stack?

Use these words to name the shapes. Circle *yes* or *no*.

sphere	rectangular prism	cylinder
cube	cone	

Shape	Name of shape	2 or more flat surfaces?
1. 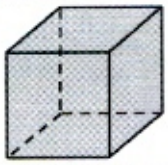	_____	yes no
2. 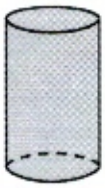	_____	yes no
3. 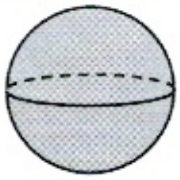	_____	yes no
4. 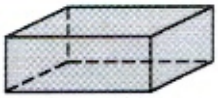	_____	yes no
5. 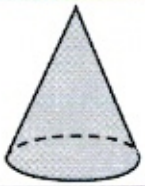	_____	yes no

Writing and Reasoning Describe when a shape can stack.

_____

_____

© Houghton Mifflin Harcourt Publishing Company